TEKS/TAKS SPIRALED PRACTICE 31
Grade 6

1. Mr. Jones designed a tile pattern for his front entry hall. He made $\frac{1}{6}$ of the tile pattern sunflower yellow, $\frac{1}{4}$ of the tile pattern sage green, and the rest of the tile pattern white. What fraction of the tile pattern was not white?

A $\frac{2}{10}$

B $\frac{5}{12}$

C $\frac{1}{2}$

D Not Here

2. For any circle the ratio of the diameter to the radius is-

F 3 to 1

G 2 to 1

H 1 to 2

J 1 to 3

3. The table below shows the number of used cars sold at the Bill's Auto Sales for the last four months.

Used Cars

Month	Number Sold
April	15
May	22
June	18
July	12

Which bar graph best represents the information in the table?

A

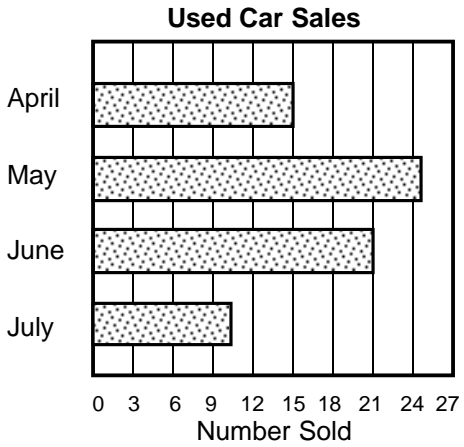

C

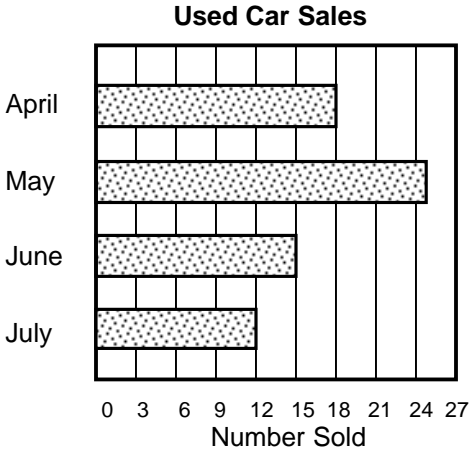

B

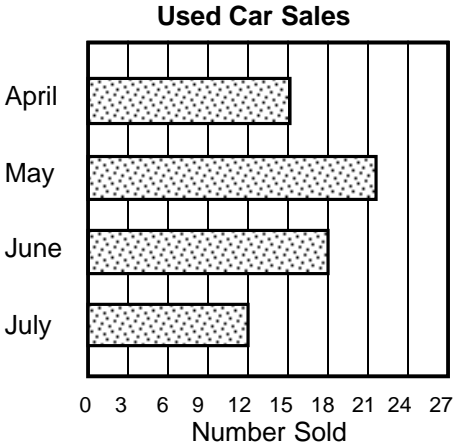

D

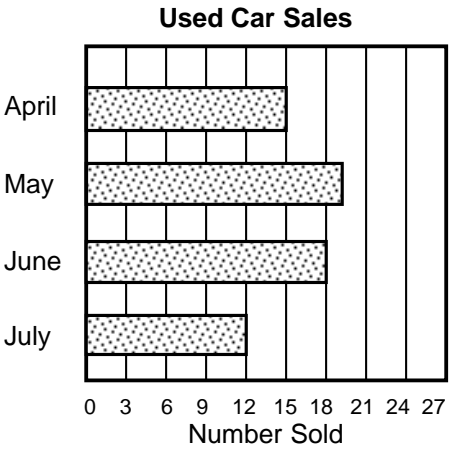