TEKS/TAKS SPIRALED PRACTICE 35
Grade 6

1. During the past 8 weeks, Toby made between \$43 and \$49 on his paper route each week. Which could be the total amount that he made on his paper route the last 8 weeks?

A Less than 250

B Between 250 and 350

C Between 350 and 400

D More than 400

2.

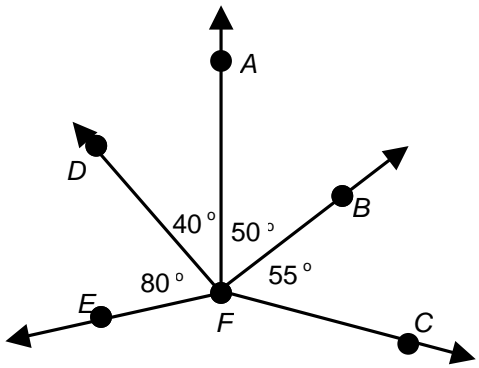

Which angle is a right angle?

F $\angle EFA$

G $\angle CFA$

H $\angle AFD$

J $\angle BFD$

3.

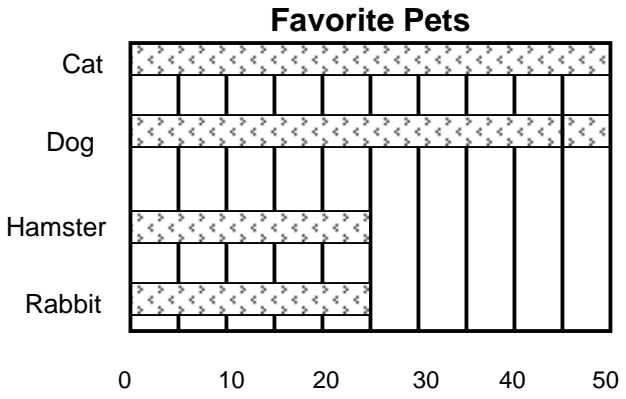

The local newspaper asked the sixth grade class what type pet they preferred. The information is given below.

Which circle graph best represents the same information as the bar graph?

A

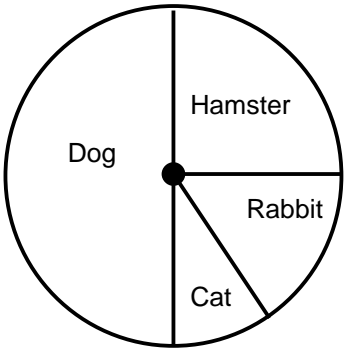

C

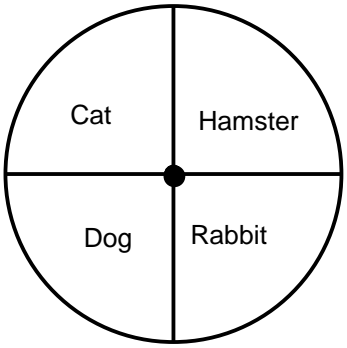

B

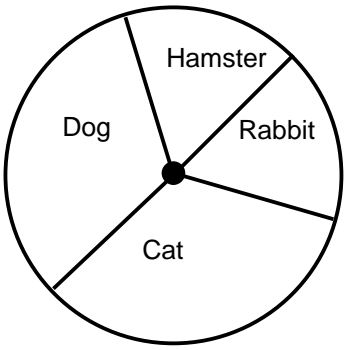

D

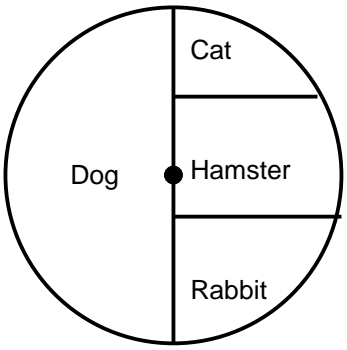